Level 1 – Piano Test

Name: _____

1.

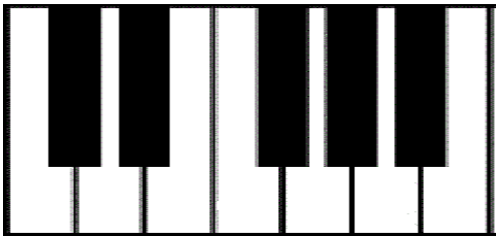

Write the letters C, D & G on the correct keys:

2. What is the number of the thumb? _____

3. What is the number of the middle finger? _____ /5

4.

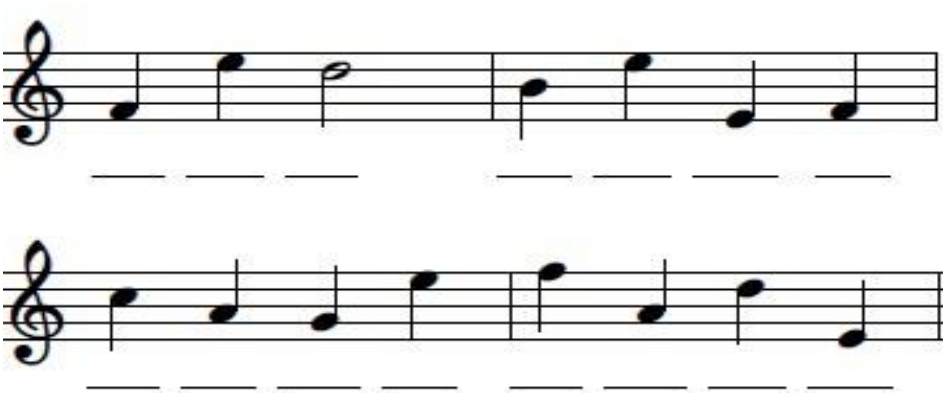

Name the following notes:

5.

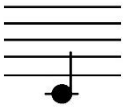

What note is this? /15

_____

6.

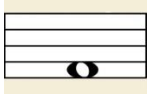

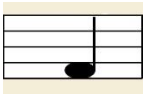

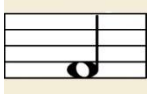

Name these types of notes & their lengths:

_____ _____ _____ /7

=_____beats =_____beats =_____beats

7.

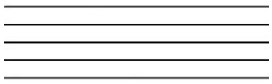

What is the name of this?

_____ /3

Total Score /30